Shading shapes

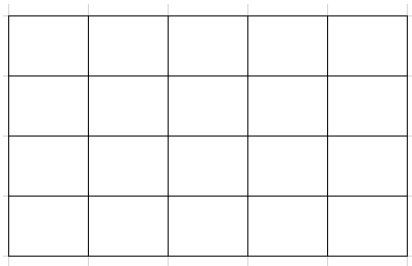

What is $\frac{1}{2}$ of 20?

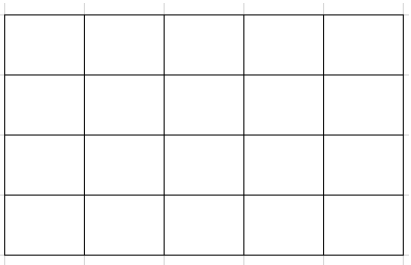

What is $\frac{1}{5}$ of 20?

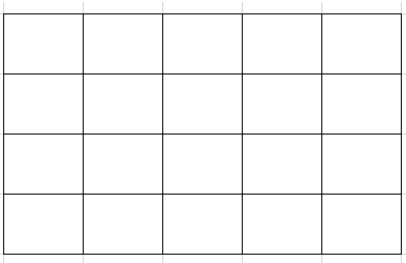

What is $\frac{1}{4}$ of 20?

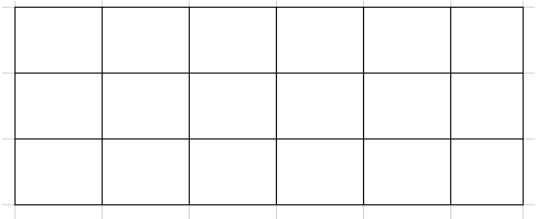

What is $\frac{1}{3}$ of 18?

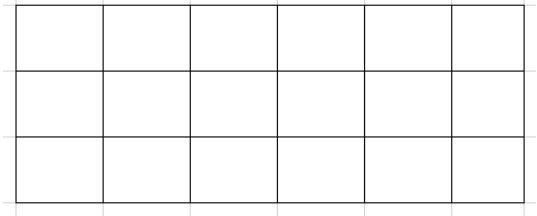

Shade $\frac{1}{2}$ of 18?

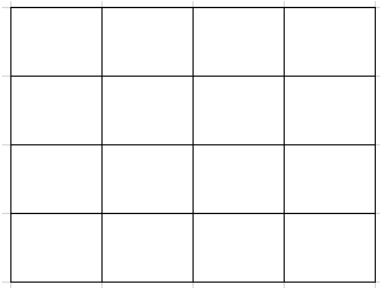

Shade $\frac{1}{4}$ of 16?