Multiplication as Repeated Addition

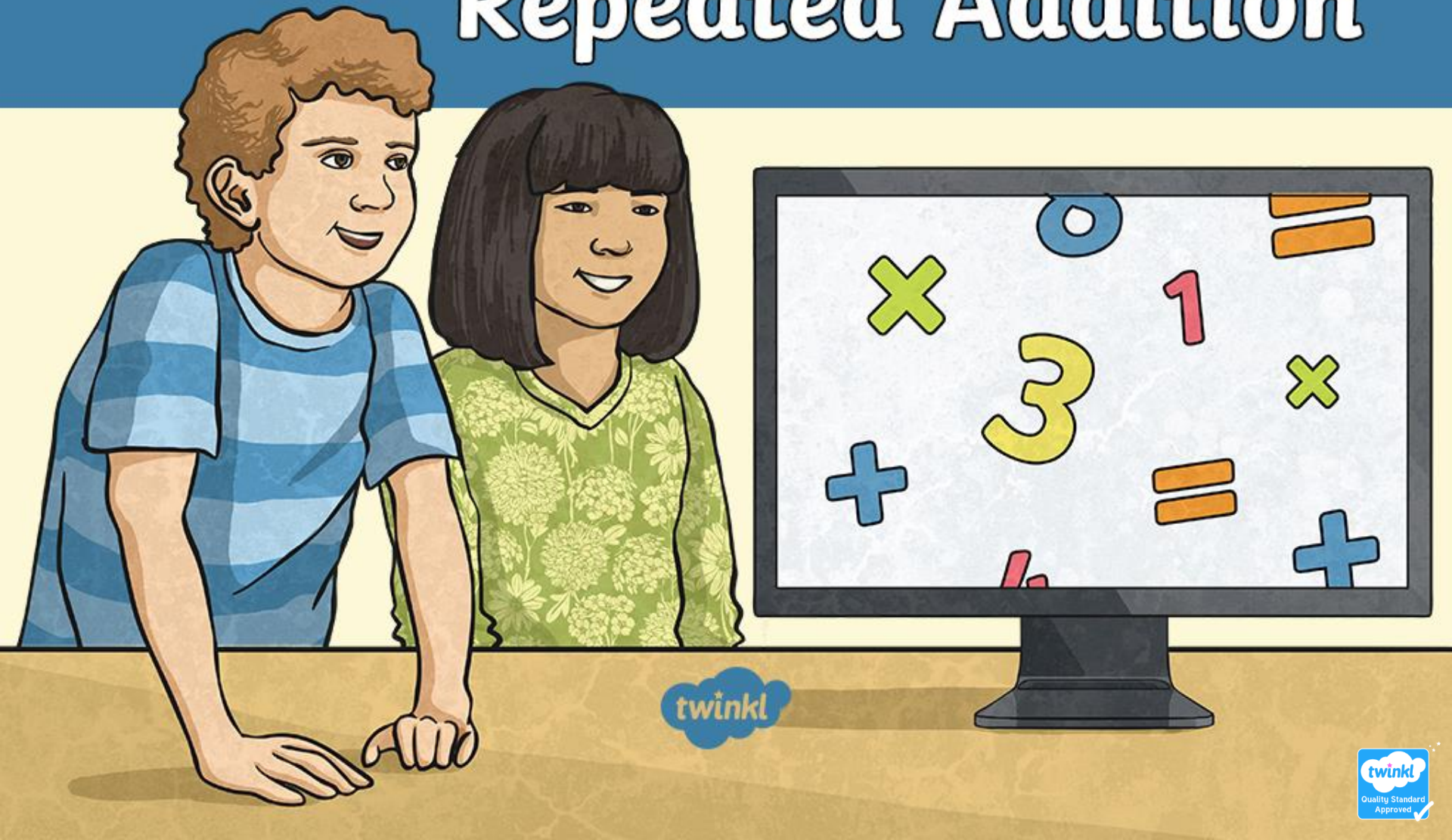

twinkl
Quality Standard Approved

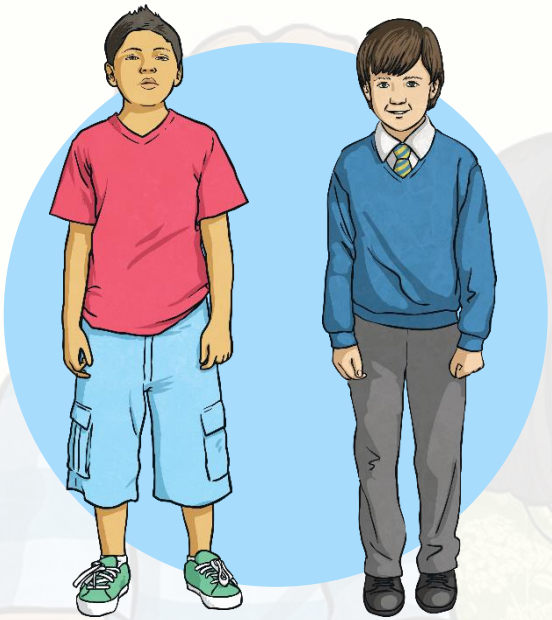

Each boy is wearing 2 shoes. There are 4 boys.

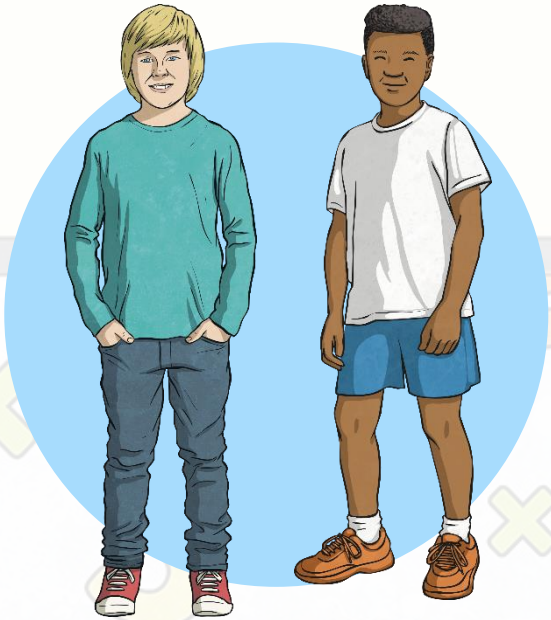

Let's add the shoes.

2 + 2 + 2 + 2 = 8

How many times do you see the number 2?	**4**
We can write this sum a different way.	**4 × 2 = 8**

twinkl.com

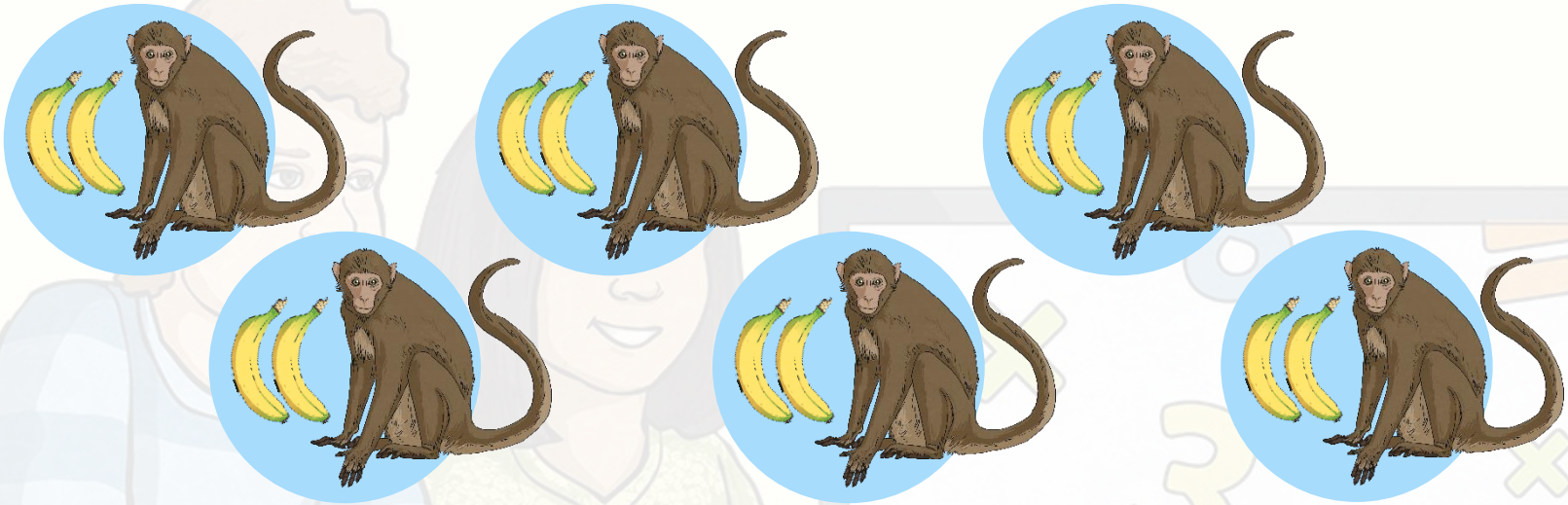

Each monkey has 2 bananas. There are 6 monkeys.

Addition sentence:	2 + 2 + 2 + 2 + 2 + 2 = 12
Multiplication sentence:	6 × 2 = 12

twinkl.com

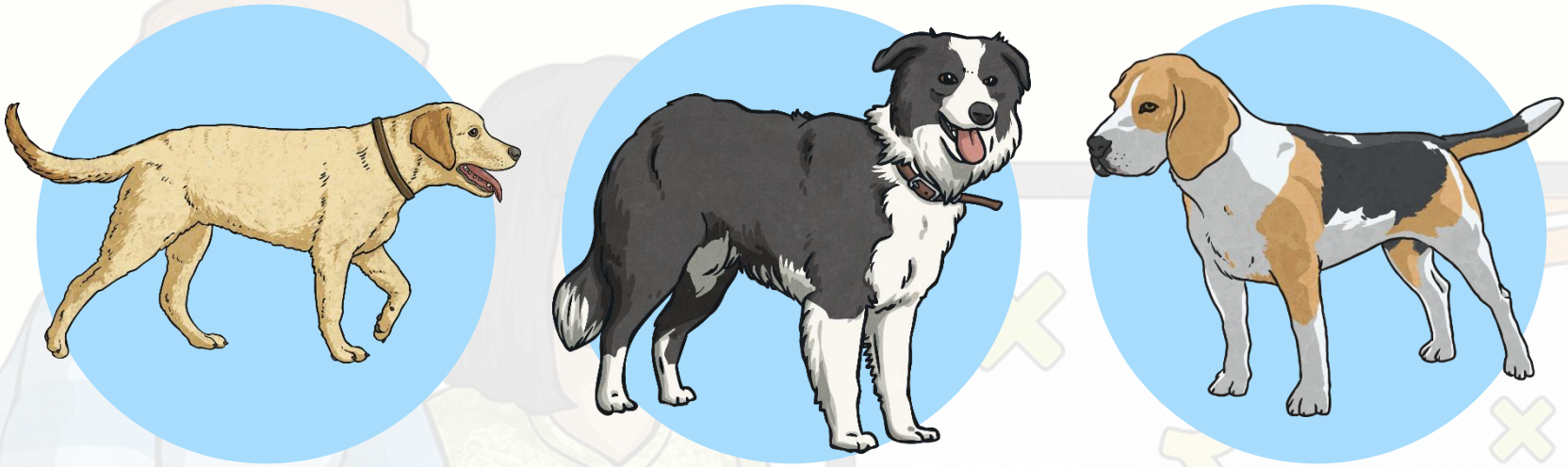

Each dog has 4 legs. There are 3 dogs here.

How do we write this as an **addition** sentence?

4 + 4 + 4 = 12

How do we write it as a **multiplication** sentence?

3 × 4 = 12

twinkl.com

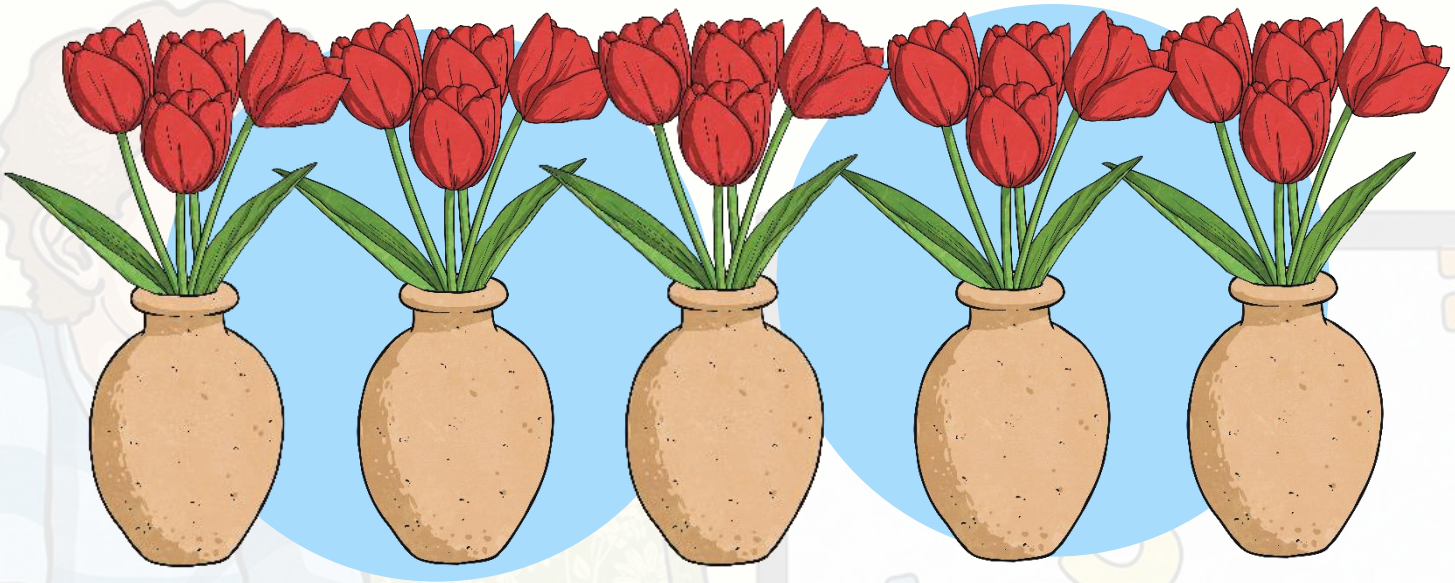

There are 4 flowers in each vase. There are 5 vases here.

How do we write this as an **addition** sentence?

4 + 4 + 4 + 4 + 4 = 20

How do we write it as a **multiplication** sentence?

5 × 4 = 20

twinkl.com

Try these with your partner.

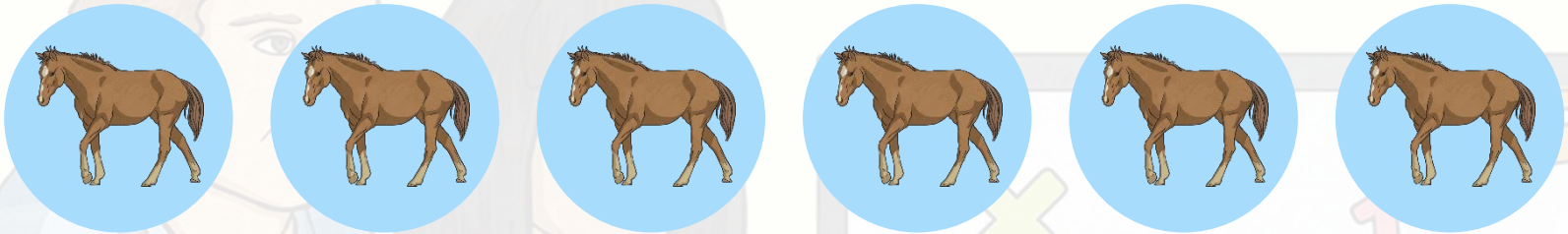

Each horse has 4 legs. There are 6 horses here.

4 + 4 + 4 + 4 + 4 + 4 = **24**

How do you write this as a multiplication sentence?	**6 × 4 = 24**
How many legs do the horses have altogether?	**24**

twinkl.com

Try these with your partner.

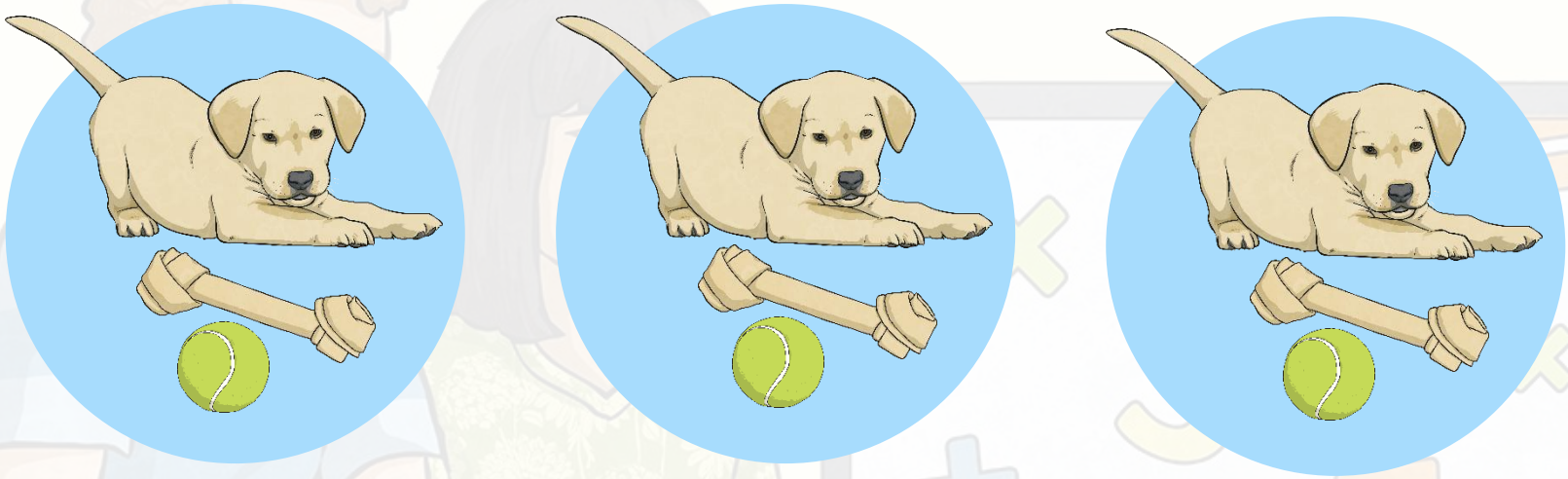

Sam had 3 puppies. Each puppy had 2 toys.

How many toys were there altogether?	**6**
How do you write that as a multiplication sentence?	**3 × 2 = 6**

twinkl.com

Try these with your partner.

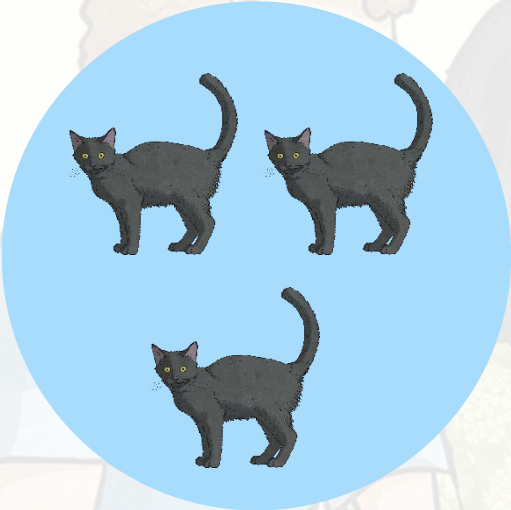

How many legs have...

...3 cats?

3 × 4 = 12

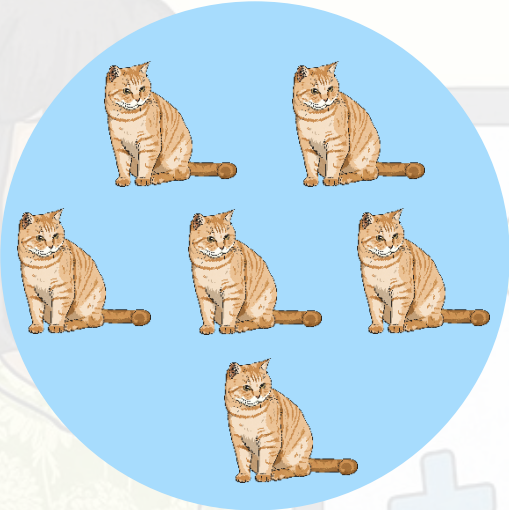

...6 cats?

6 × 4 = 24

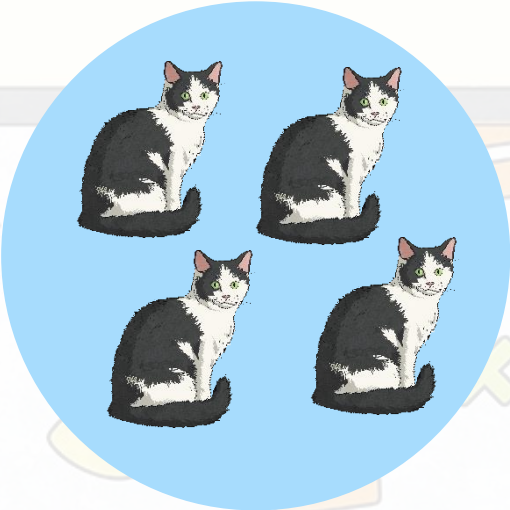

...4 cats?

Answers

twinkl.com

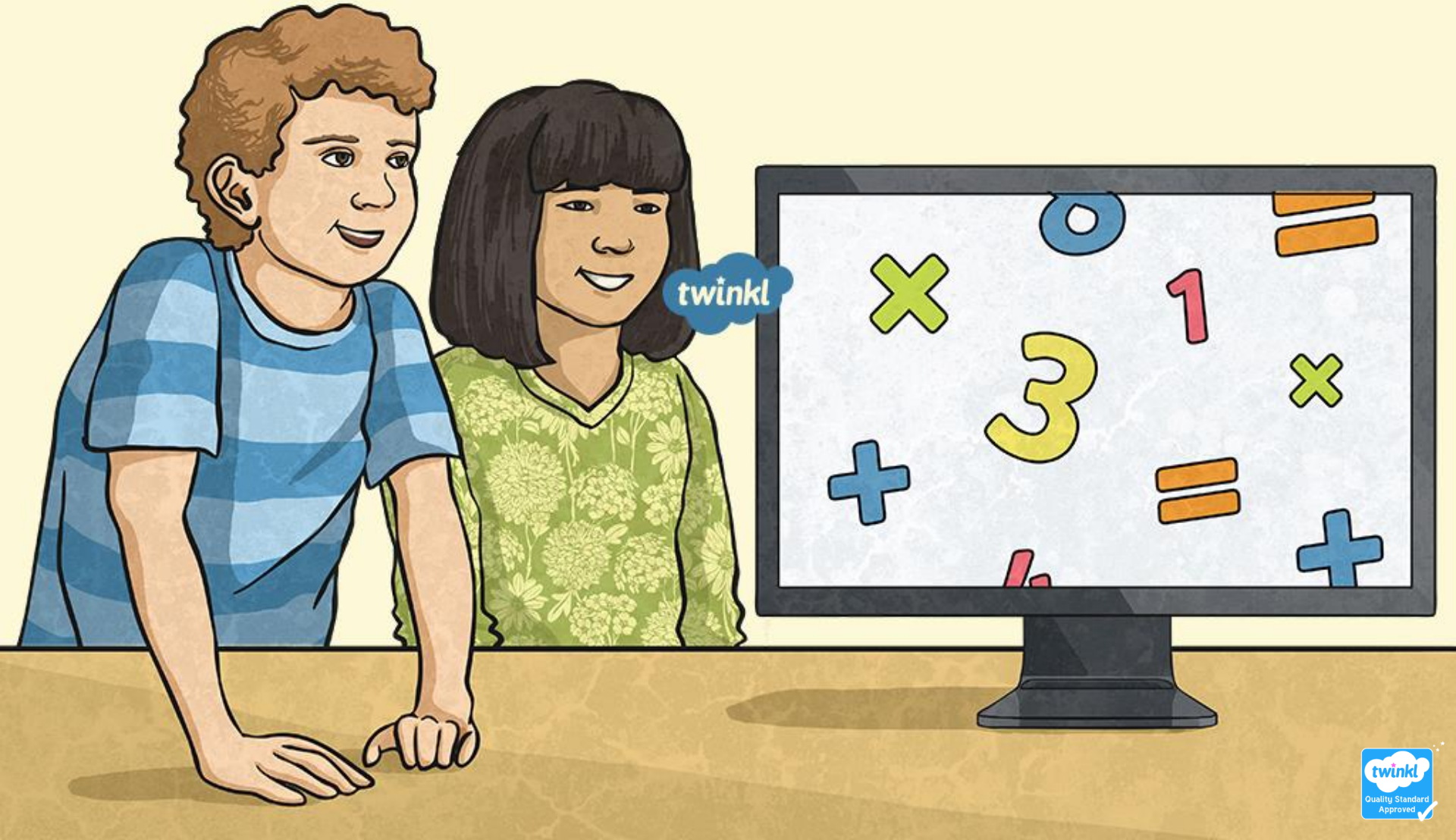
twinkl
0
1
3
twinkl
Quality Standard
Approved