Can you share the 2 penguins equally between the 2 pools?

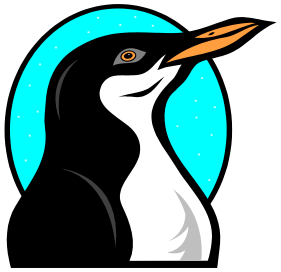

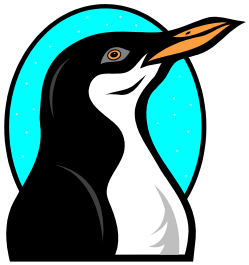

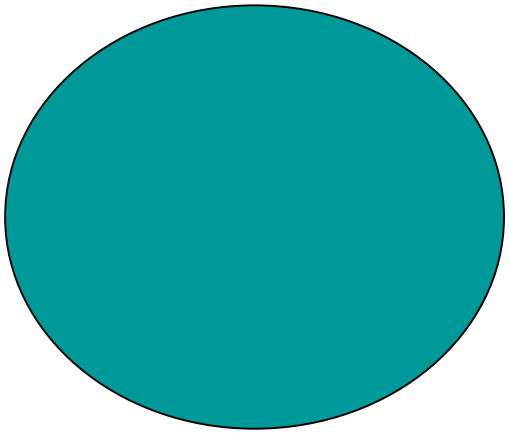

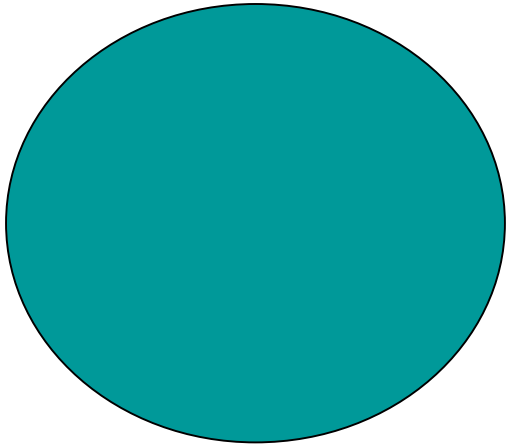

What is half of 2?

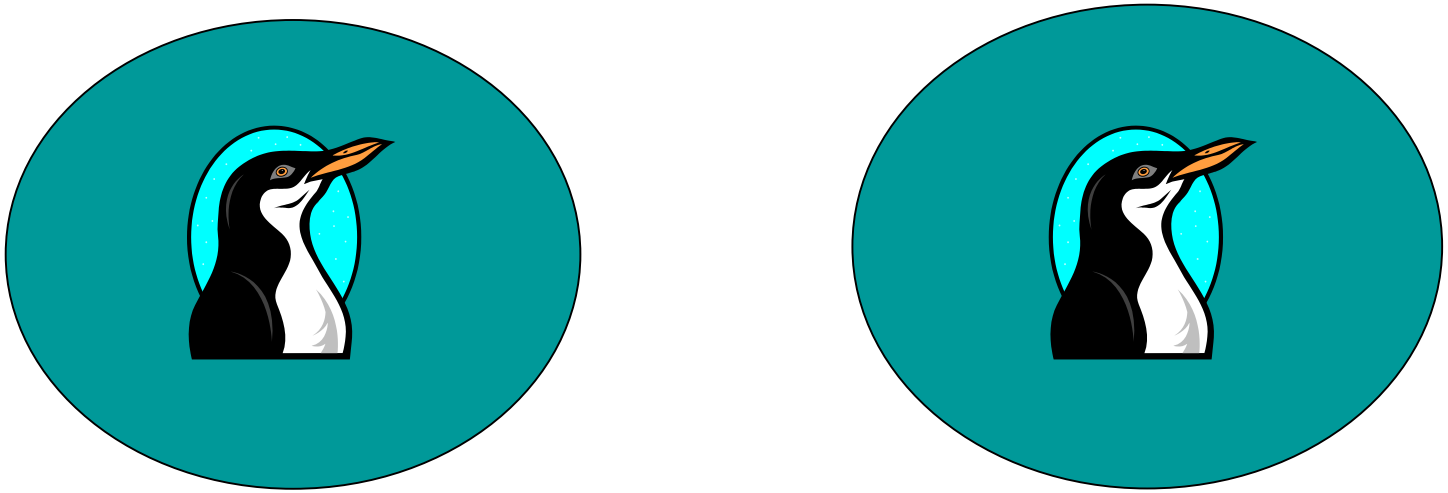

1

Can you share the 4 monkeys equally between 2 cages?

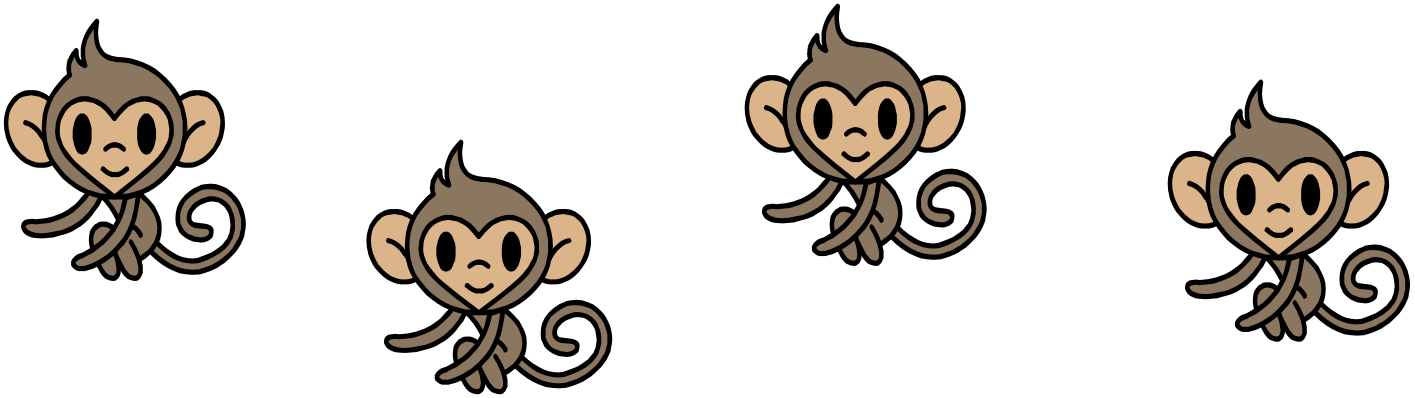

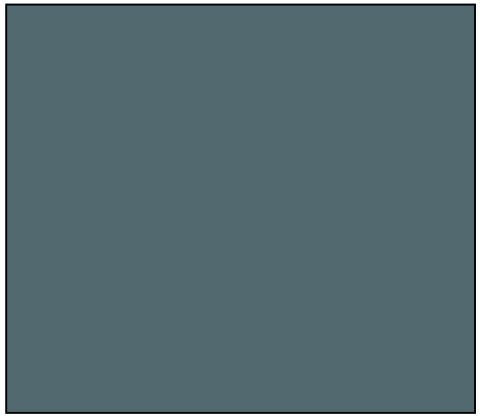

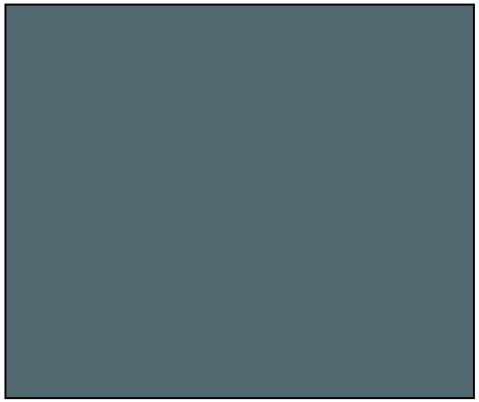

What is half of 4?

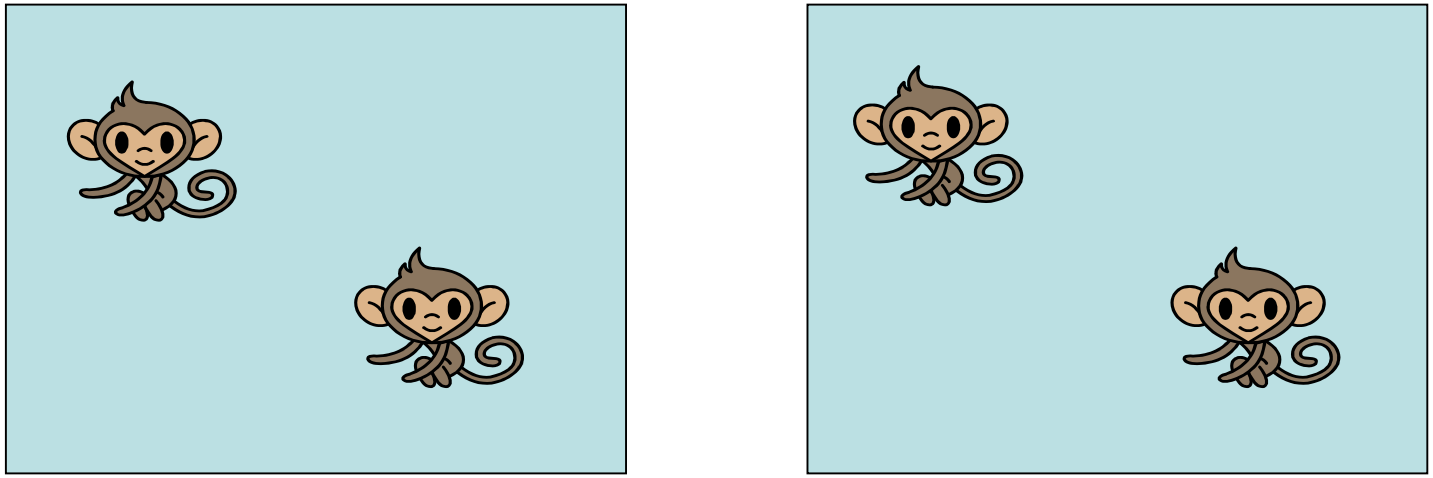

2

Can you share the 6 giraffes equally between 2 fields?

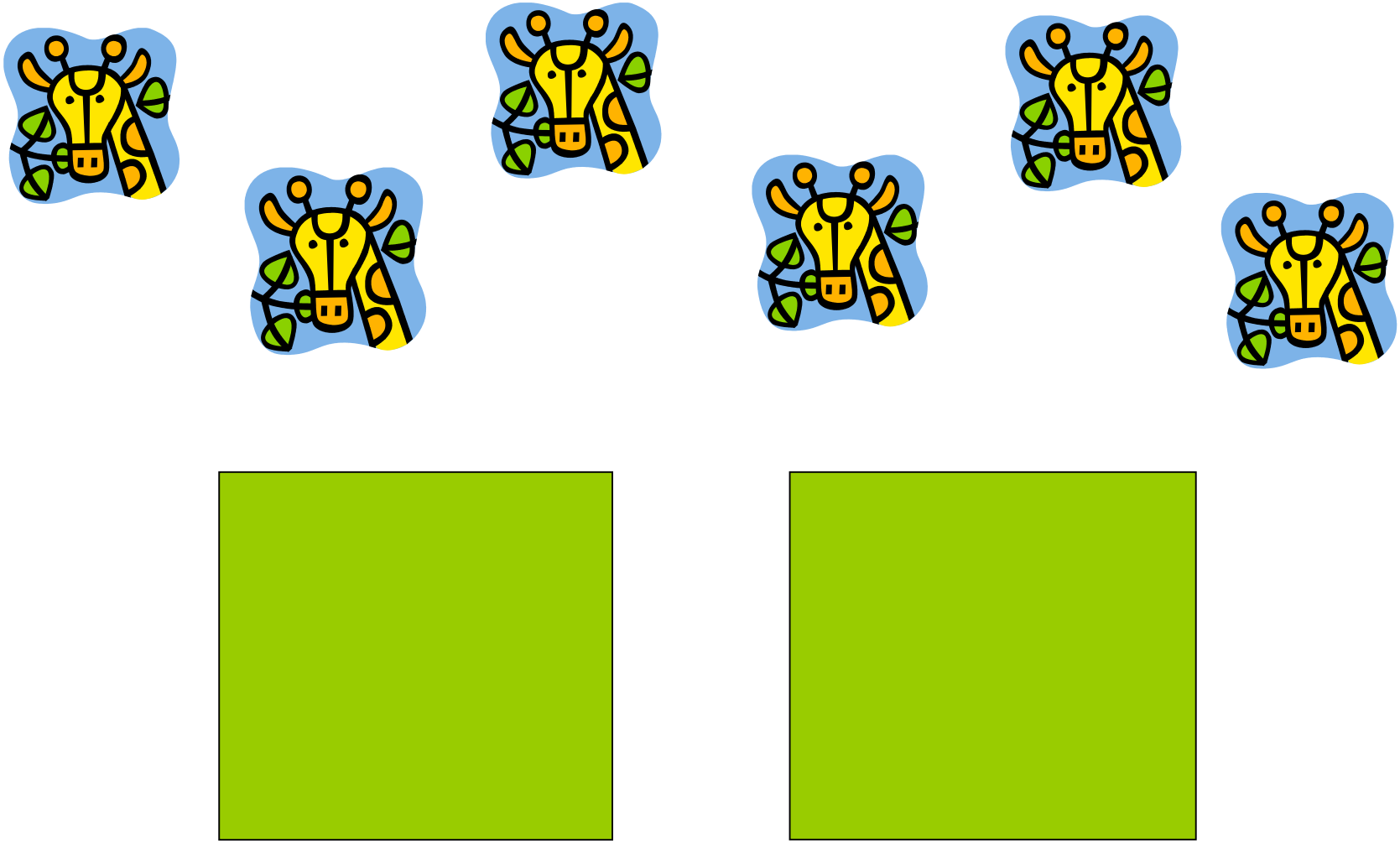

What is half of 6?

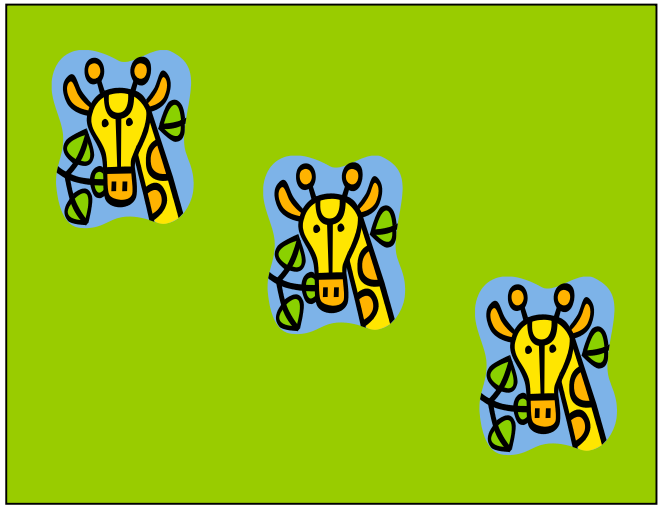

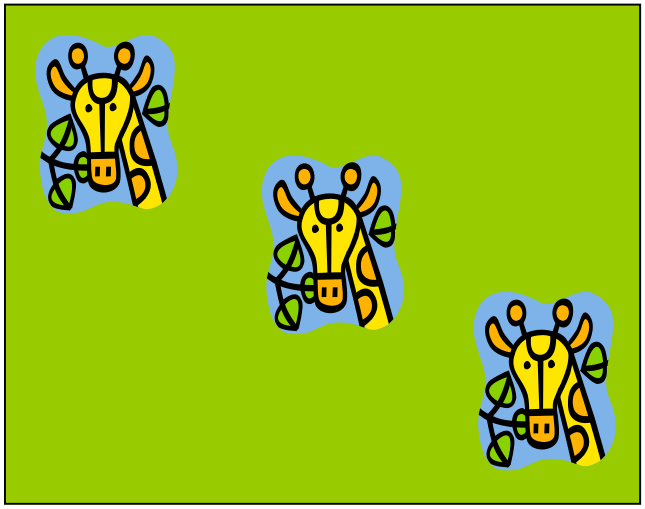

3

Can you share the 8 parrots equally between the 2 cages?

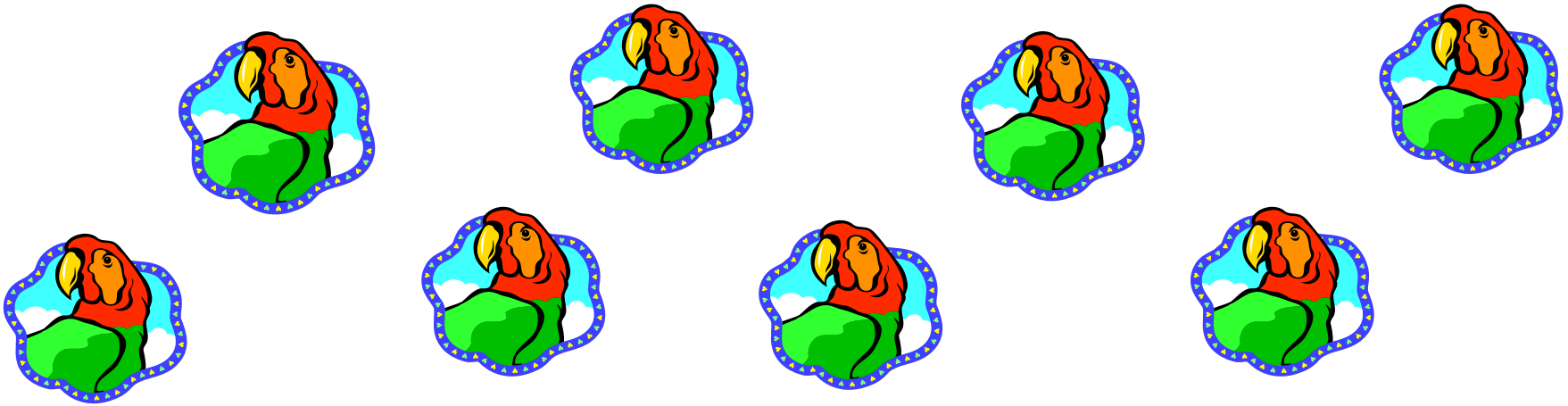

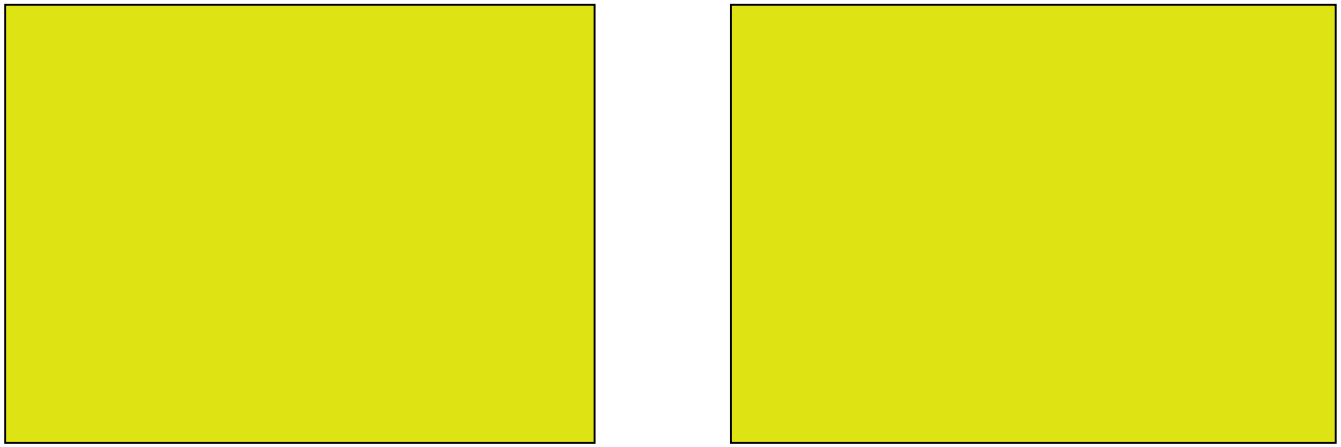

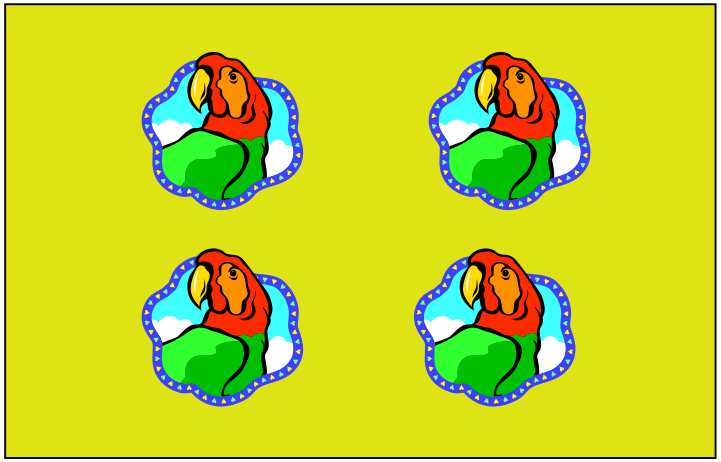

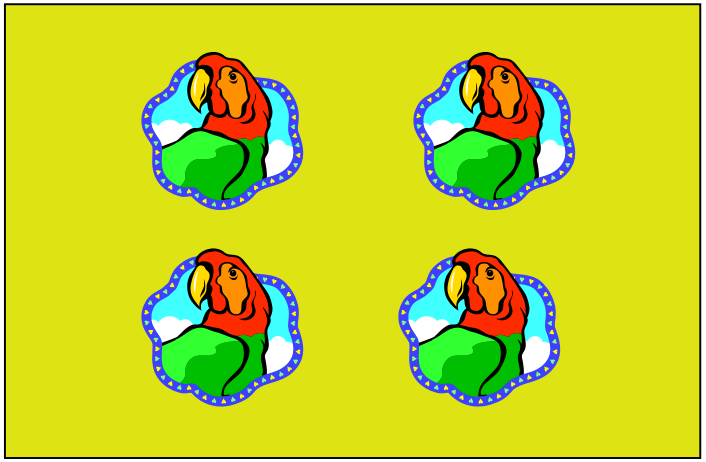

What is half of 8?

4

Can you share the10 zebras equally between the 2 fields?

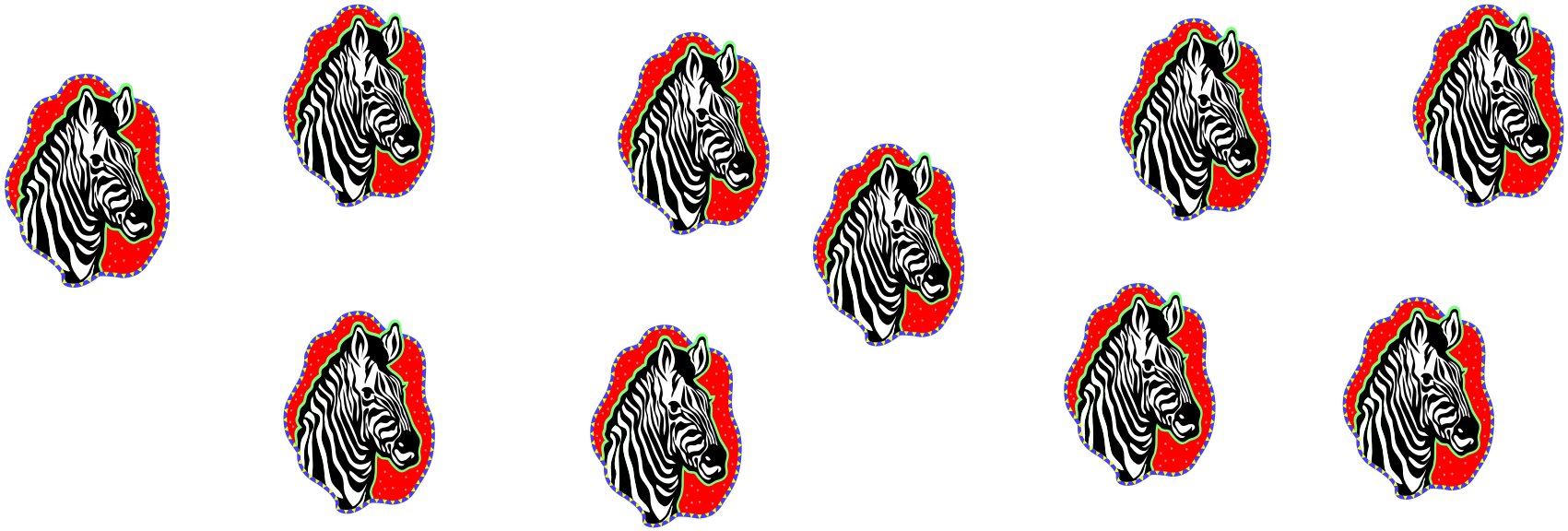

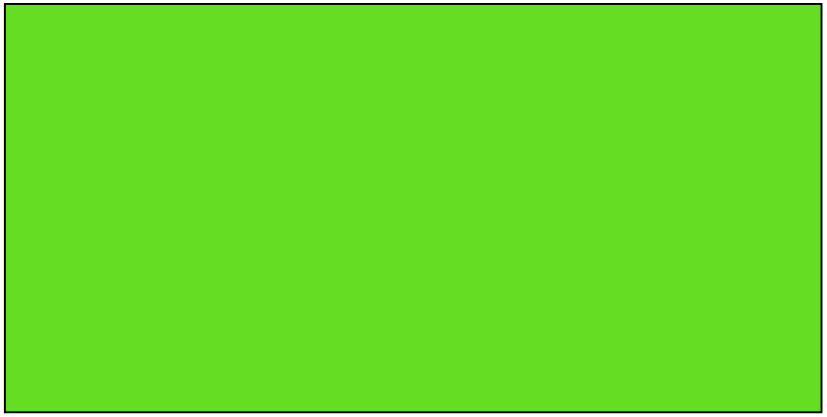

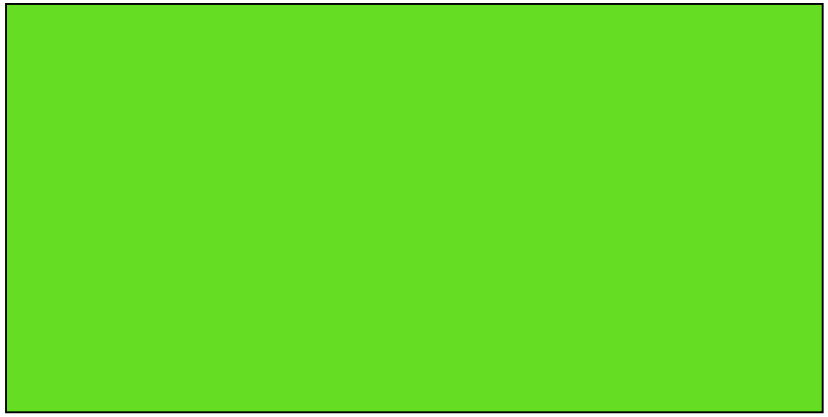

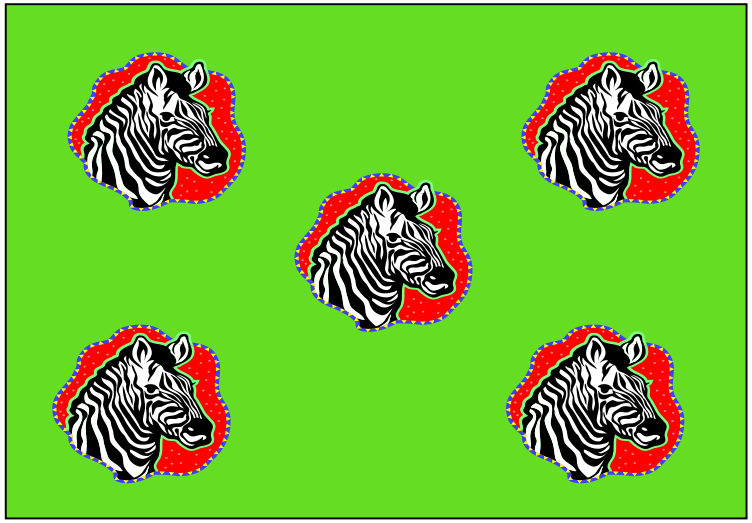

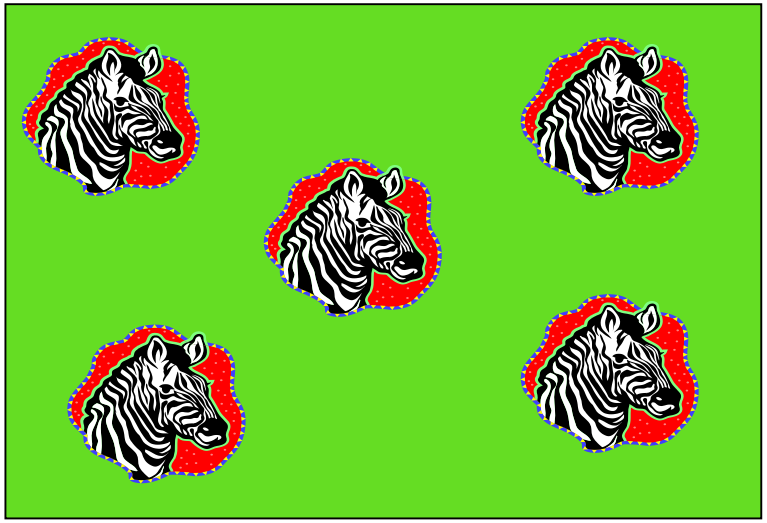

What is half of 10?

5