Which Holds More?

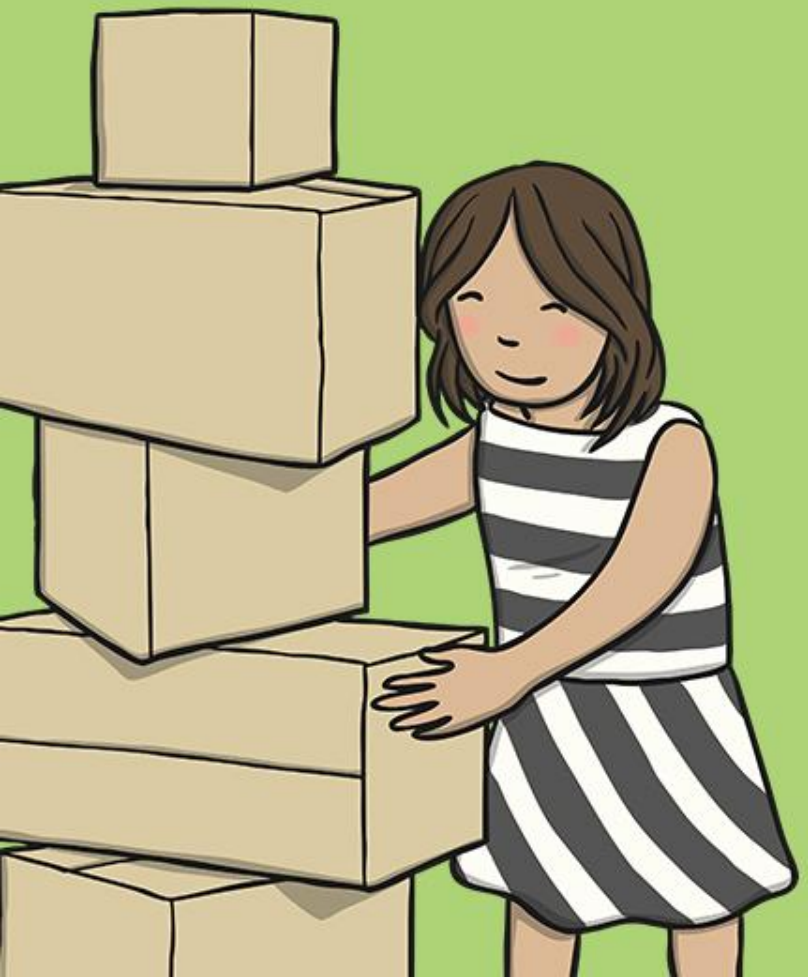

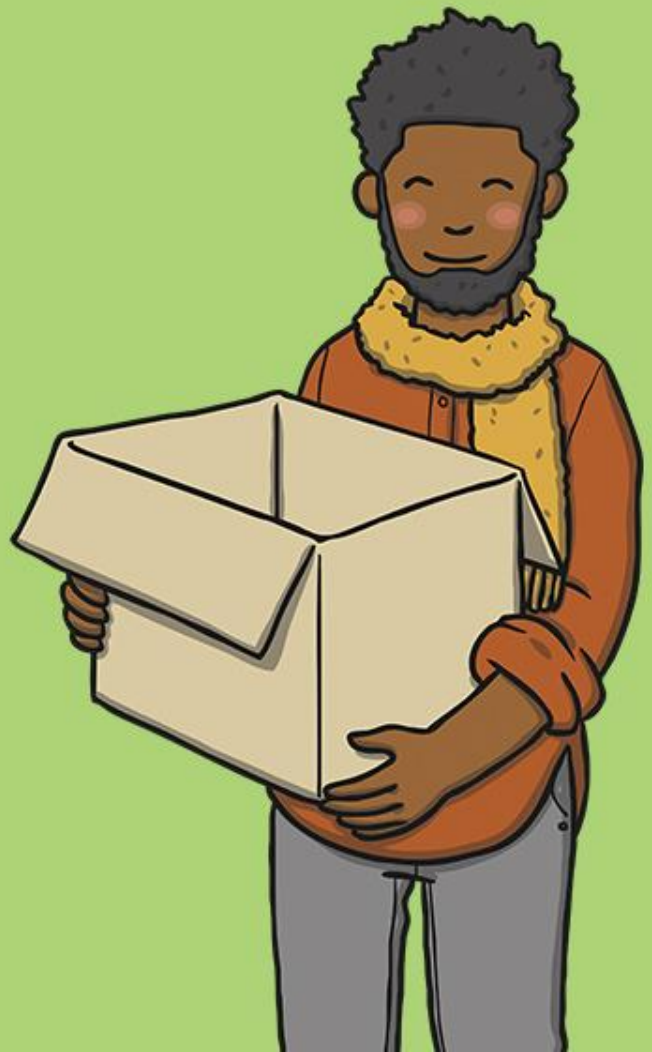

twinkl

twinkl Quality Standard Approved

Capacity
Which holds more?

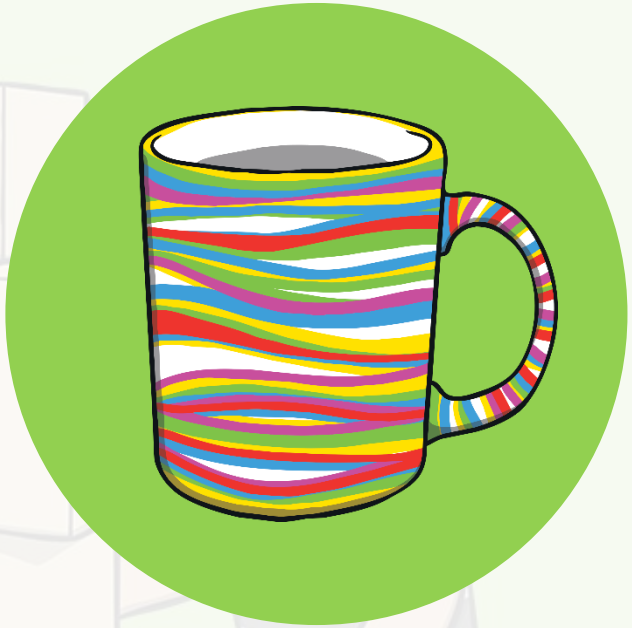

a)

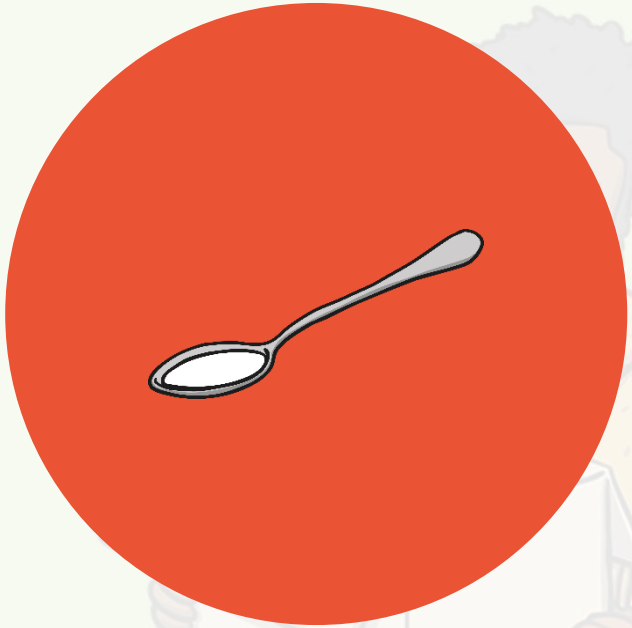

the mug

b) the tablespoon

twinkl.com

Capacity
Which holds more?

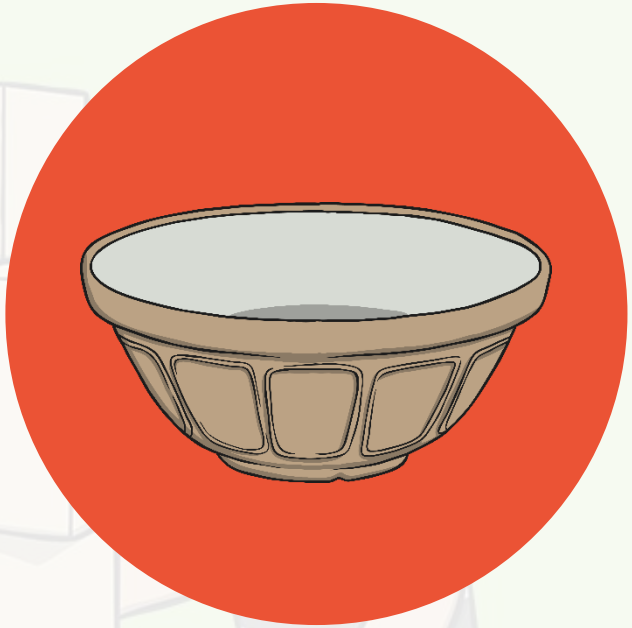

a)

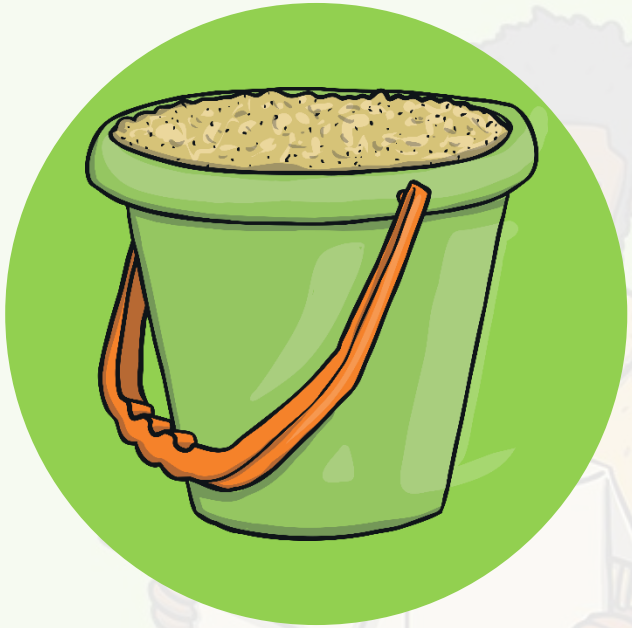

the bowl

b) the bucket

twinkl.com

Capacity
Which holds more?

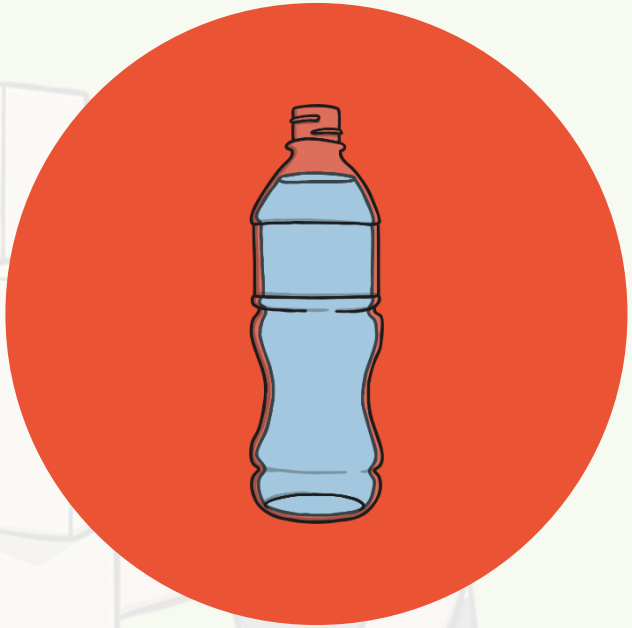

a) the water bottle

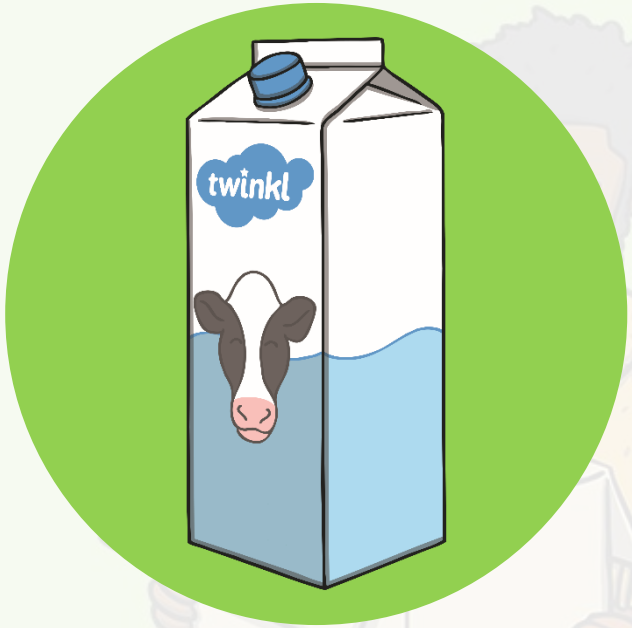

b) the milk carton

twinkl.com

Capacity
Which holds more?

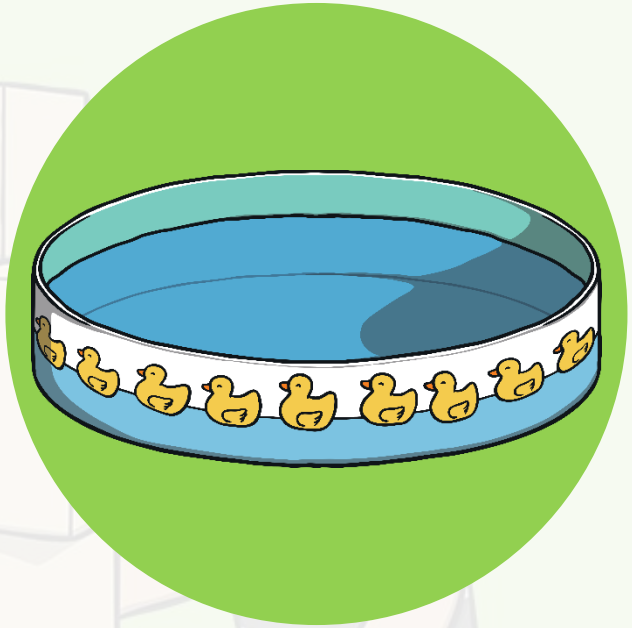

a) the kids pool

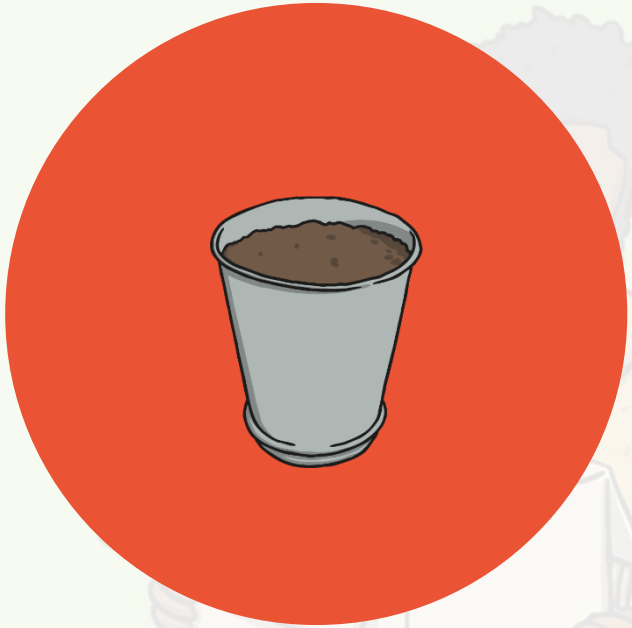

b) the plant pot

twinkl.com

Capacity
Which holds more?

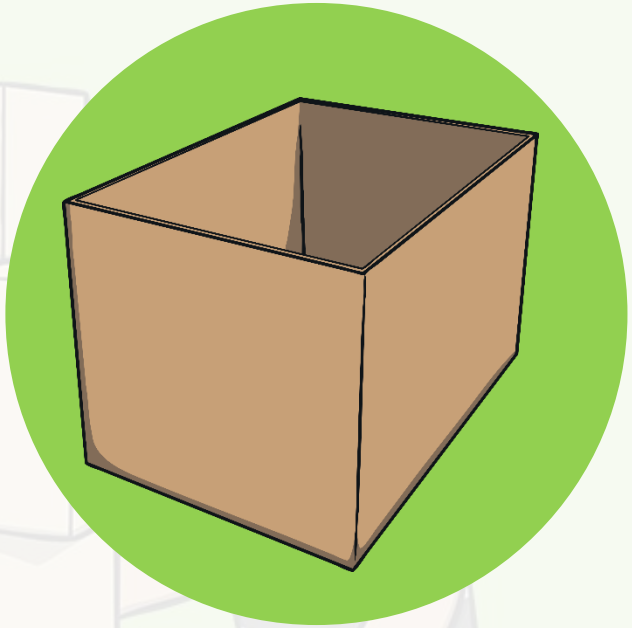

a) the box

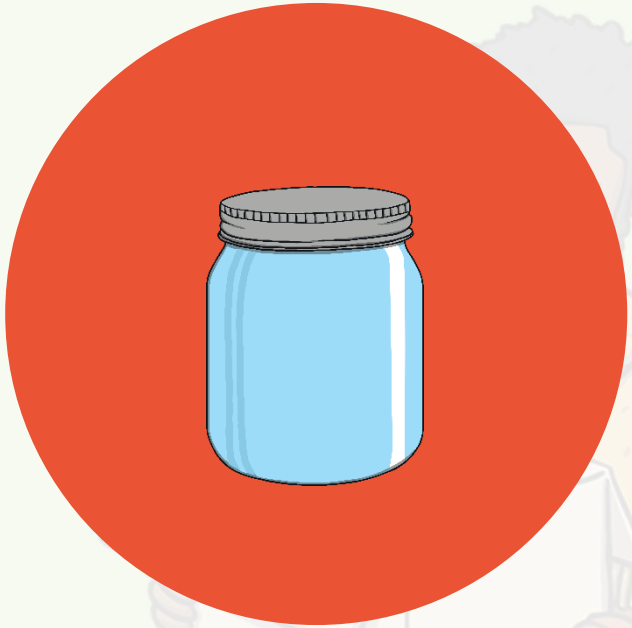

b) the jar

twinkl.com

Capacity
Which holds more?

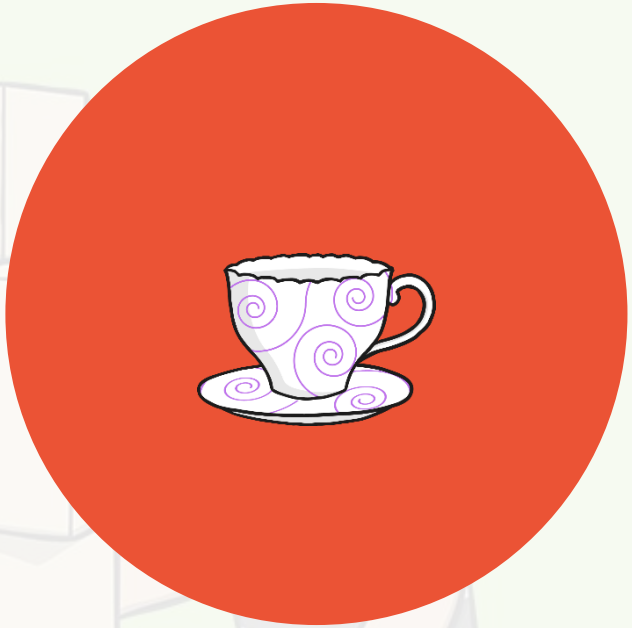

a) the teacup

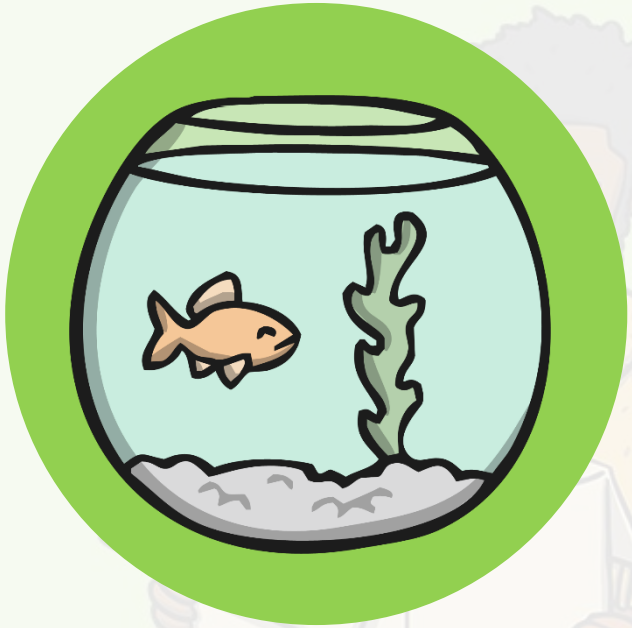

b) The fish bowl

twinkl.com

Capacity
Which holds more?

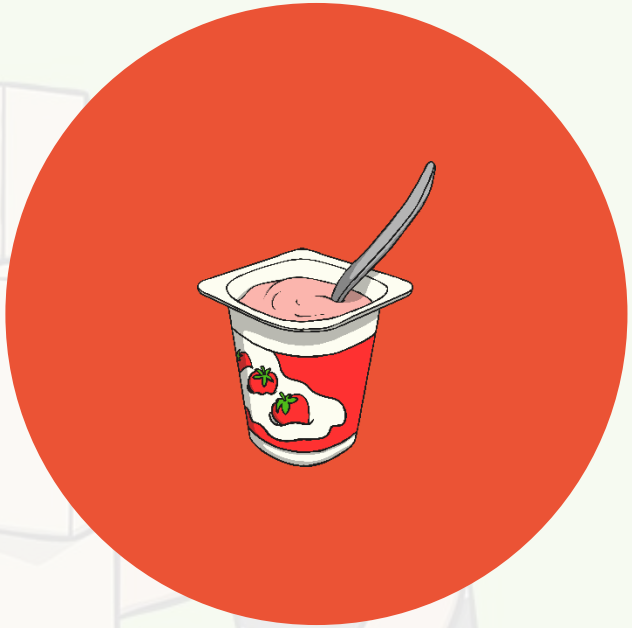

a) the yoghurt tub

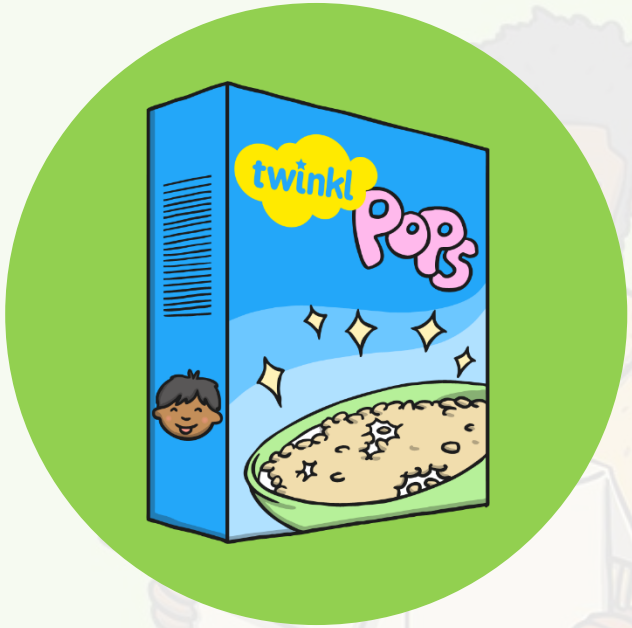

b) The cereal box

twinkl.com

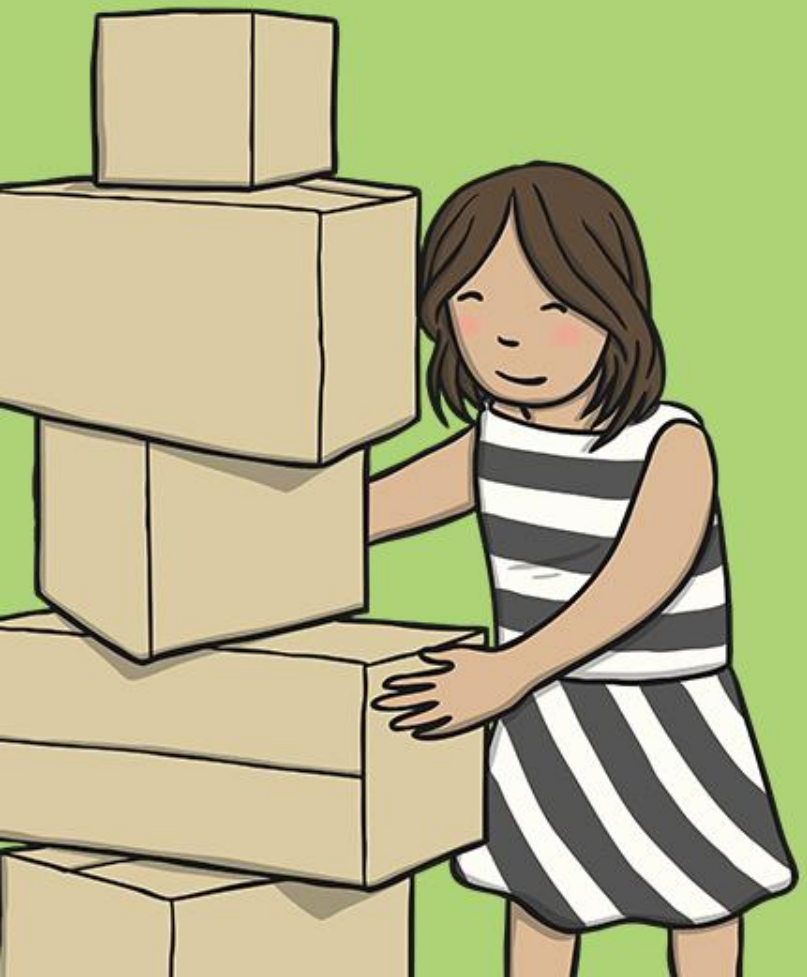

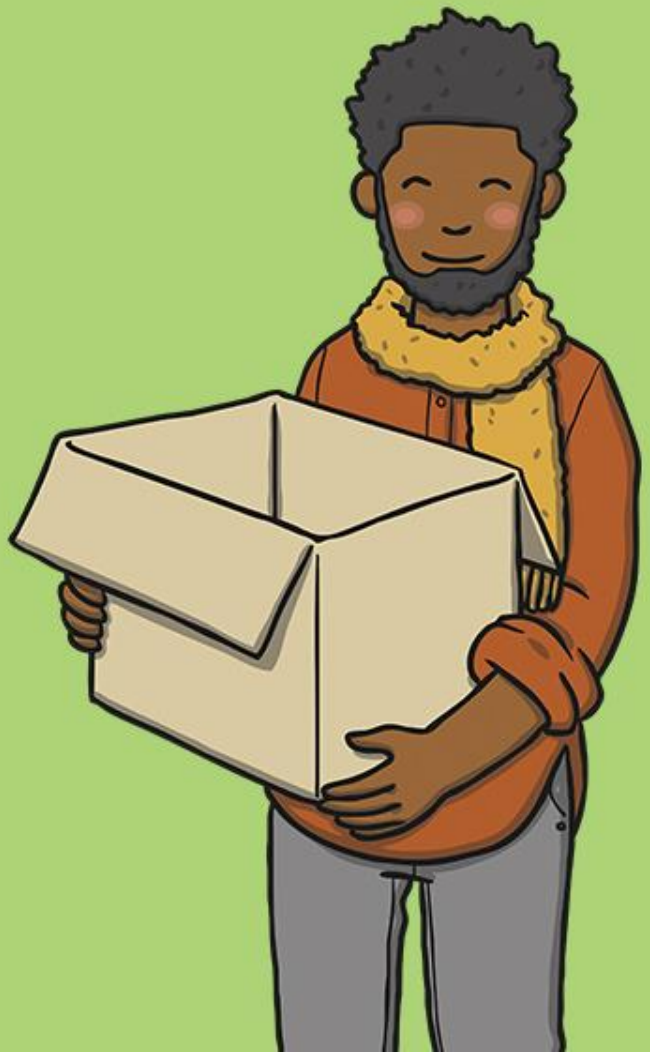

twinkl
Quality Standard Approved